Product design [Y8] – Numeracy Key Skills (1)

For the following circles, complete the missing information.

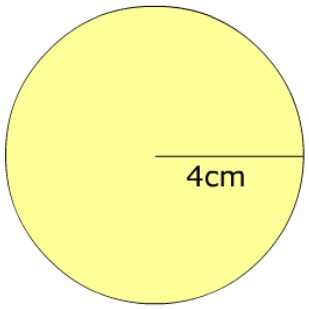	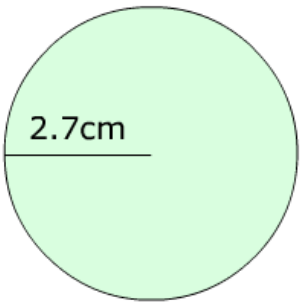	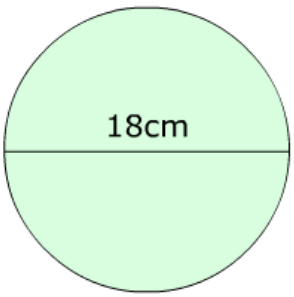	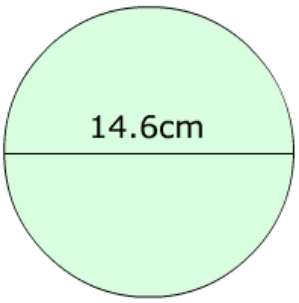
Diameter = _____ cm = _____ mm	Diameter = _____ cm = _____ mm	Radius = _____ cm = _____ mm	Radius = _____ cm = _____ mm
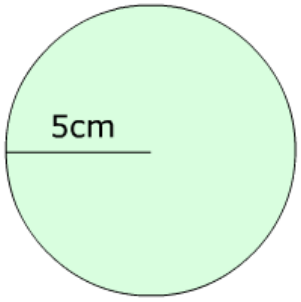	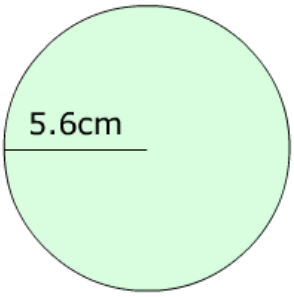	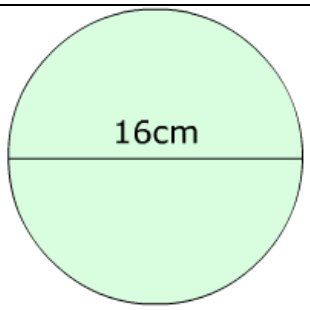	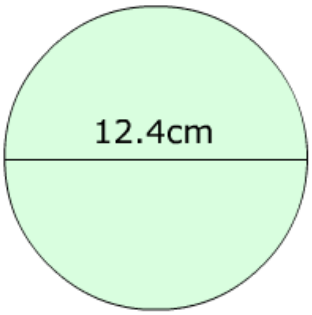
Diameter = _____ cm = _____ mm	Diameter = _____ cm = _____ mm	Radius = _____ cm = _____ mm	Radius = _____ cm = _____ mm

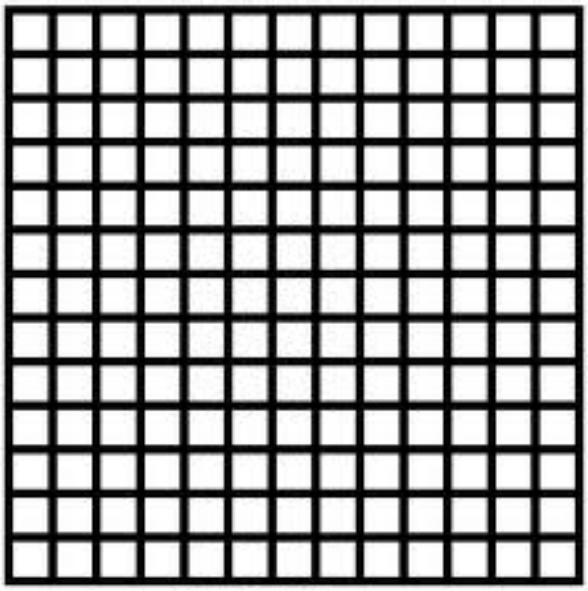

How many of the following shapes could you fit on the grid to the left:

1) Squares of side length 4?
2) Circles of diameter 3?
3) 5 x 2 rectangles ?

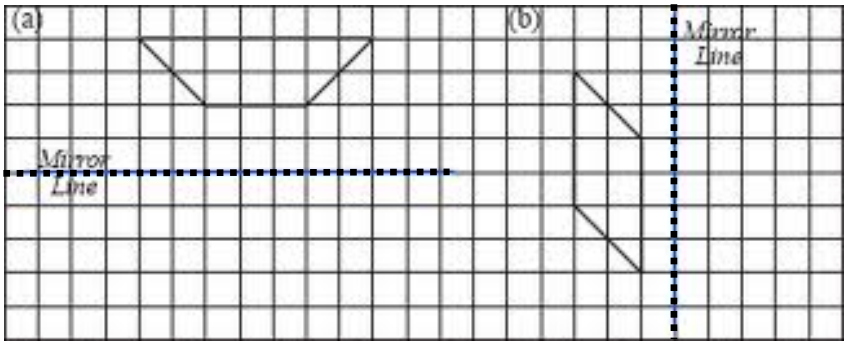

Reflect the shapes below in the mirror lines shown: