Graphics [Y8] – Numeracy Key Skills (1)

Complete the table for each shape.

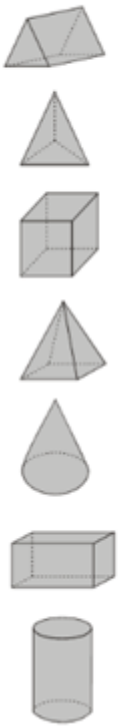

Name of shape	What 2D shapes are the faces?	Which net?
Triangular prism	2 triangles, 3 rectangles	C

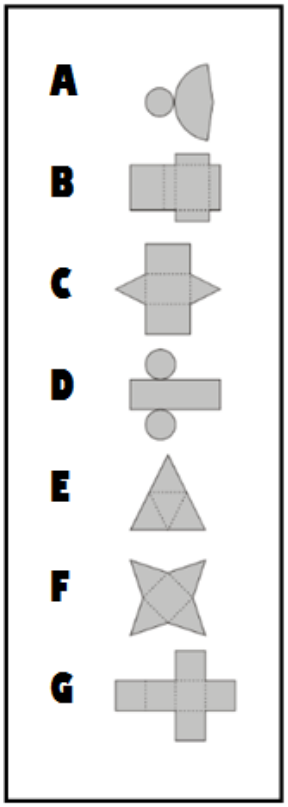

Here are the front, side and plan elevations of a solid. Which solid is it: A, B or C?

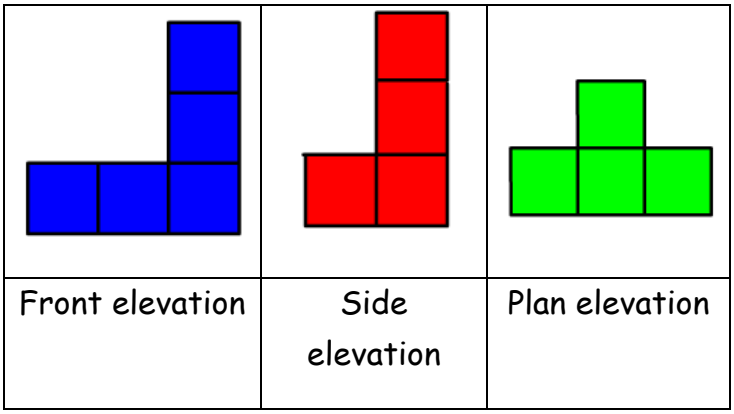

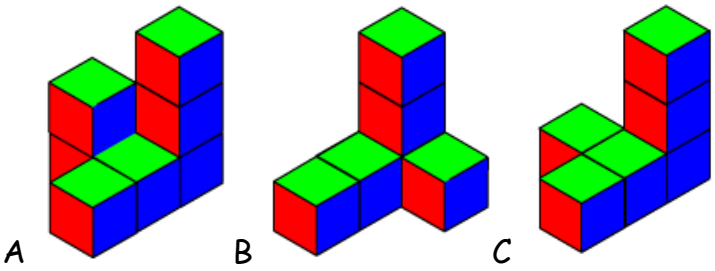

Here are the front, plan and side elevations of a solid. Draw an isometric drawing of it.

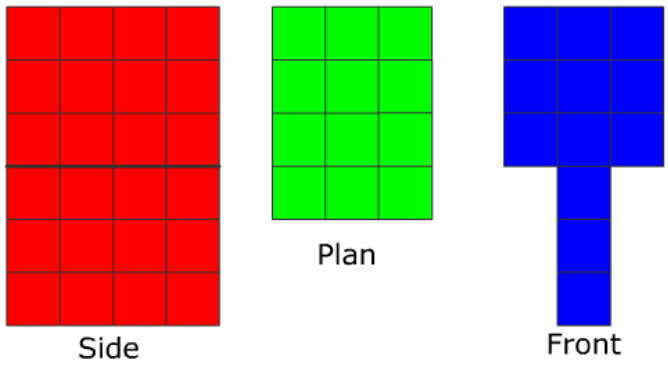

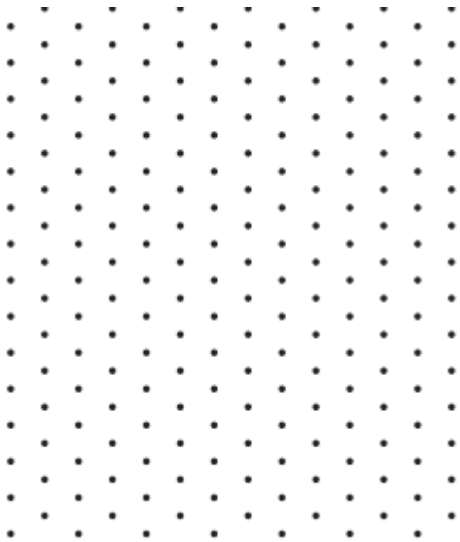